All About Number 2
Number Formation Activity

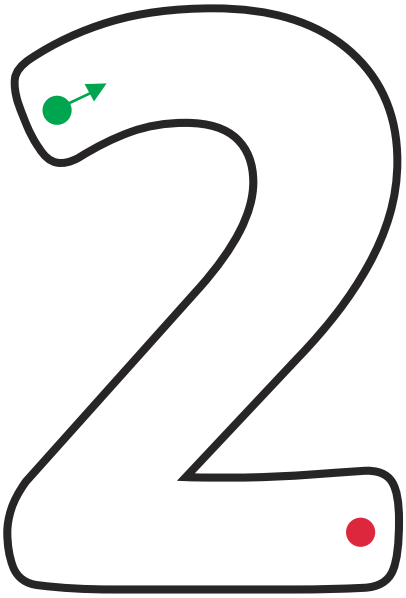

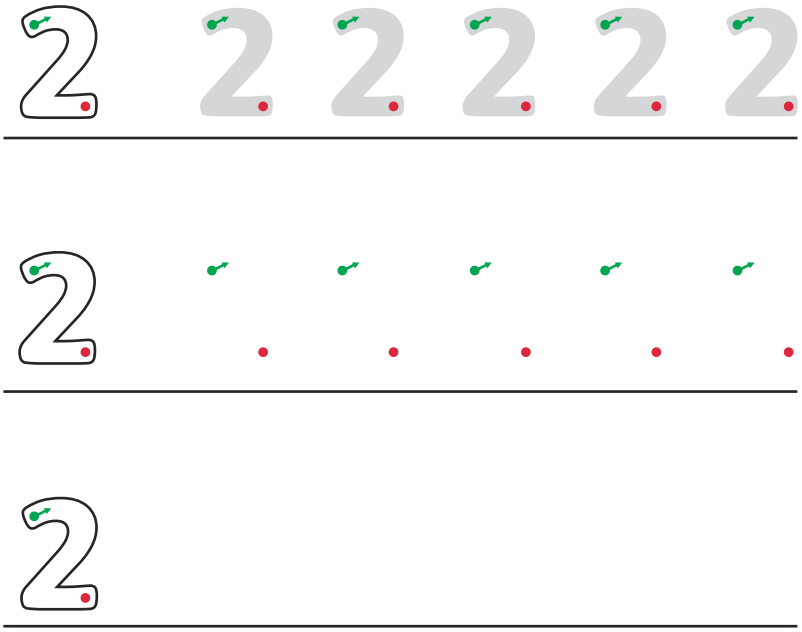

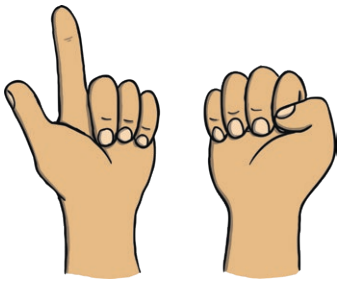

How many fingers are being shown?

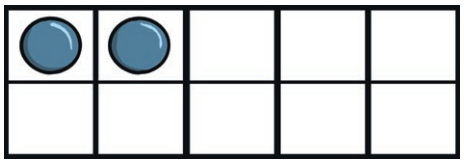

How many counters are in the ten-frame?

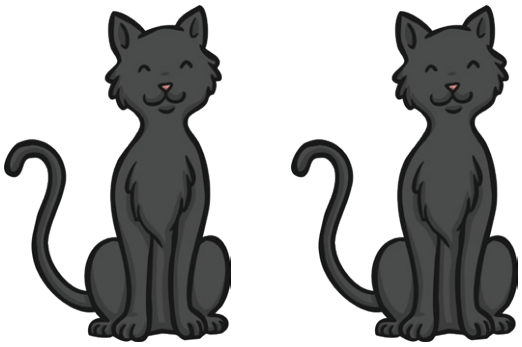

How many cats can you see?

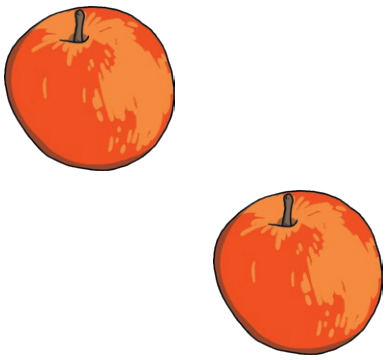

How many apples can you see?