12.7.21

Can I tell the time at o'clock? Can I draw the hands on the clocks? ◯

Can I say what the time is one or two hours before or after? ◯

Write the time shown on each clock.

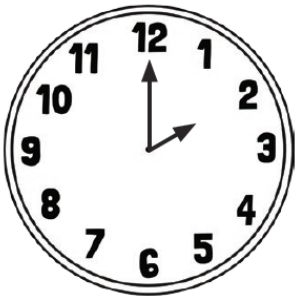

_____ o'clock

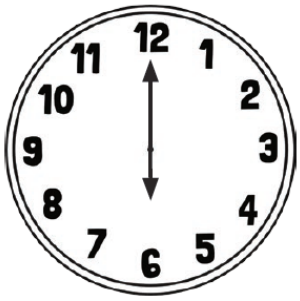

_____ o'clock

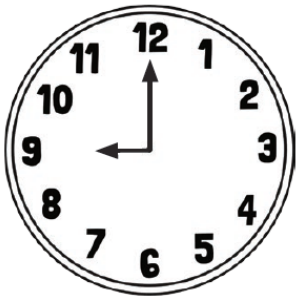

_____ o'clock

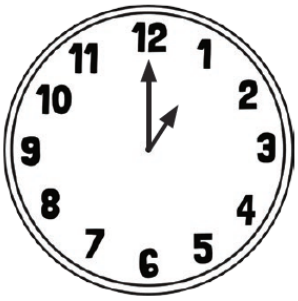

_____ o'clock

Write the time that is **1 hour after** the given time.

_____ o'clock _____ o'clock _____ o'clock _____ o'clock

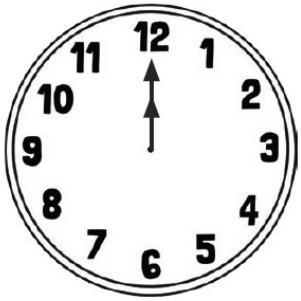

_____ o'clock

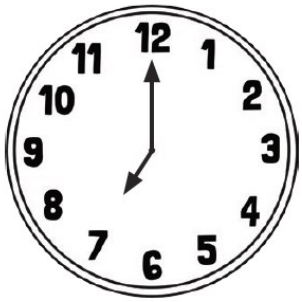

_____ o'clock

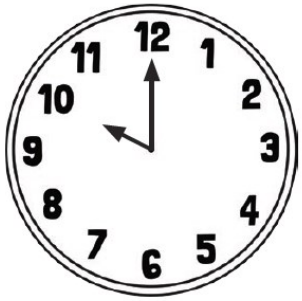

_____ o'clock

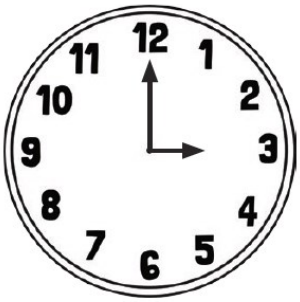

_____ o'clock

Write the time that is **2 hours before** the given time.

_____ o'clock _____ o'clock _____ o'clock _____ o'clock

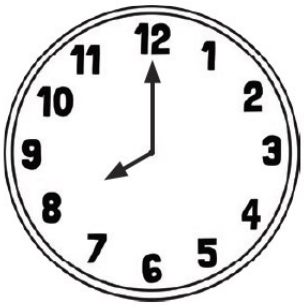

_____ o'clock

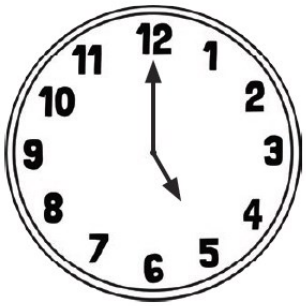

_____ o'clock

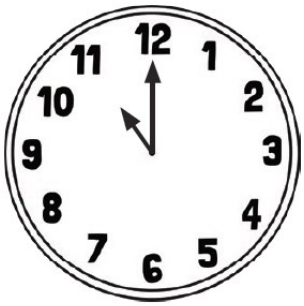

_____ o'clock

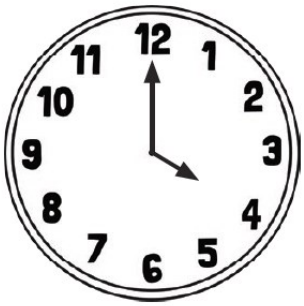

_____ o'clock

Write the time that is **2 hours after** the given time.

_____ o'clock _____ o'clock _____ o'clock _____ o'clock

Draw the time on each clock that is **1 hour after** the given time.

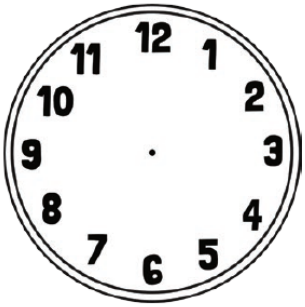

5 o'clock

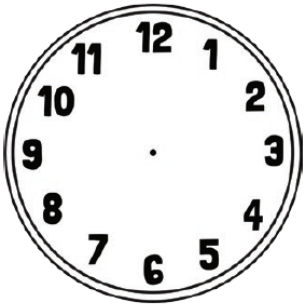

11 o'clock

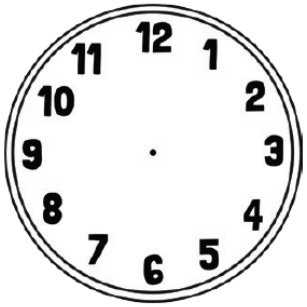

4 o'clock

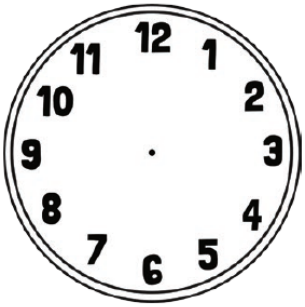

9 o'clock

Draw the time on each clock that is **2 hours before** the given time.

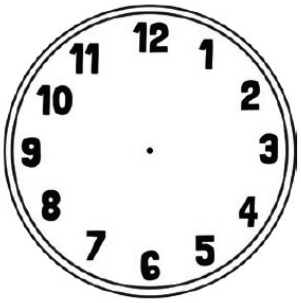

1 o'clock

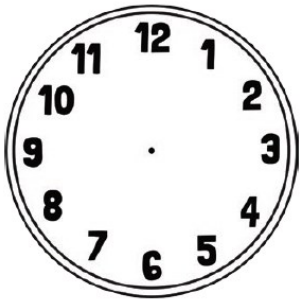

10 o'clock

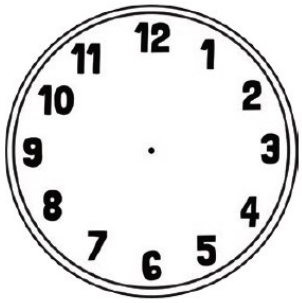

2 o'clock

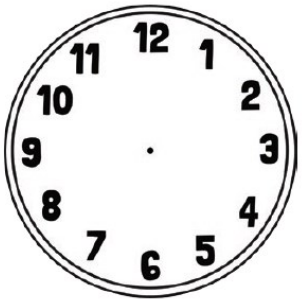

6 o'clock

Draw the time on each clock that is **2 hours after** the given time.

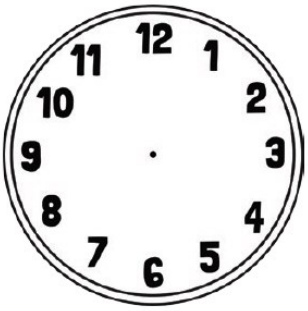

3 o'clock

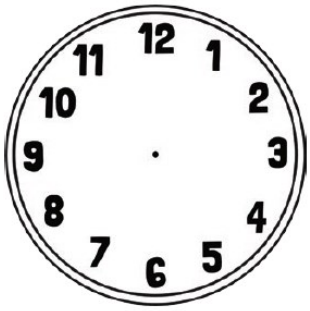

8 o'clock

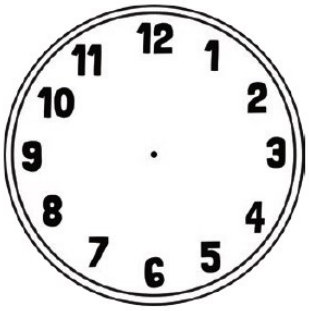

12 o'clock

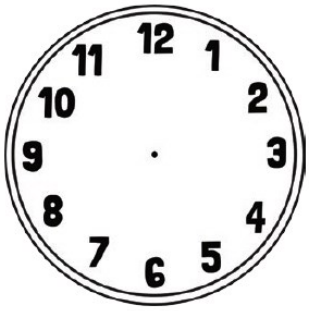

7 o'clock