What do you do at these times?

..... o'clock	..... o'clock	..... o'clock
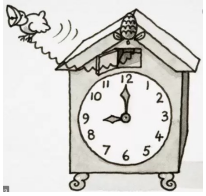	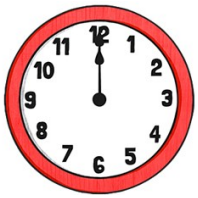	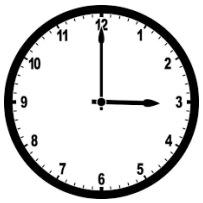

Complete either the table above or below.

What do you do at these times?

9 o'clock	12 o'clock	3 o'clock
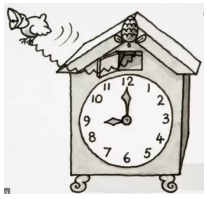	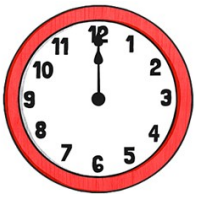	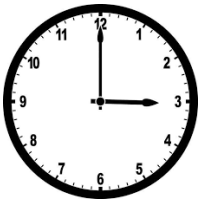

Challenge questions:

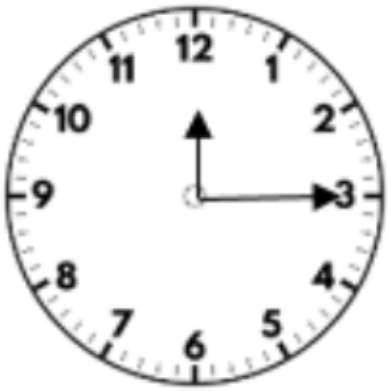

The time is 3 o'clock.

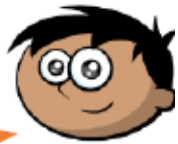

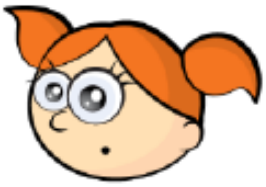

Amir

Can you spot Amir's mistake?

When it is 11 o'clock both hands point at 11

Alex

Is Alex correct?
Explain your reasoning.