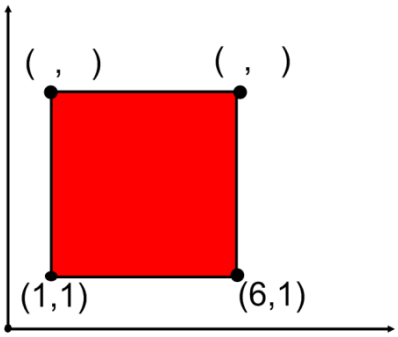
(,)
(,)
(1,1)
(6,1)

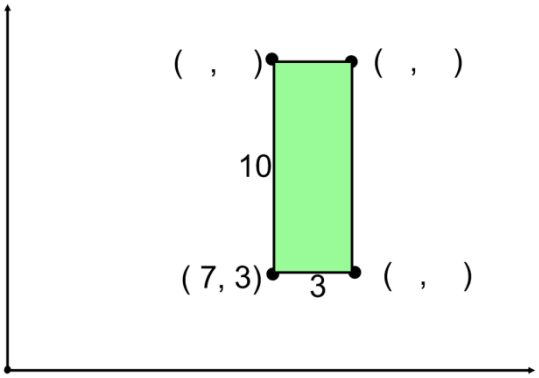
(,)
(,)
10
(7, 3)
3
(,)

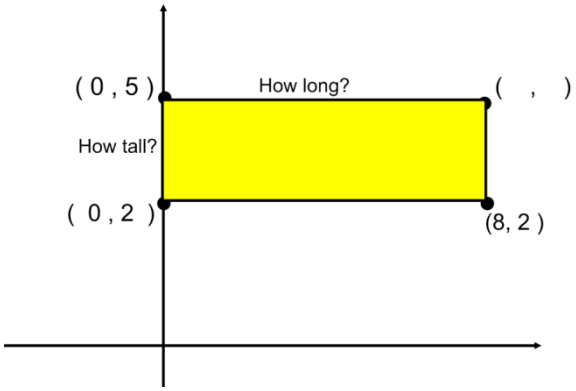
(0 , 5)
How long?
(,)
How tall?
(0 , 2)
(8, 2)

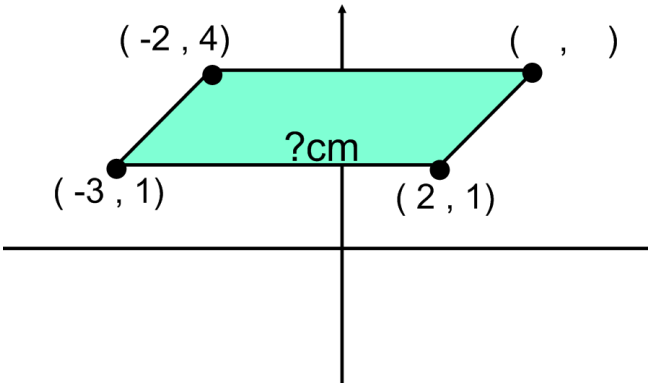
(-2 , 4)
(,)
?cm
(-3 , 1)
(2 , 1)

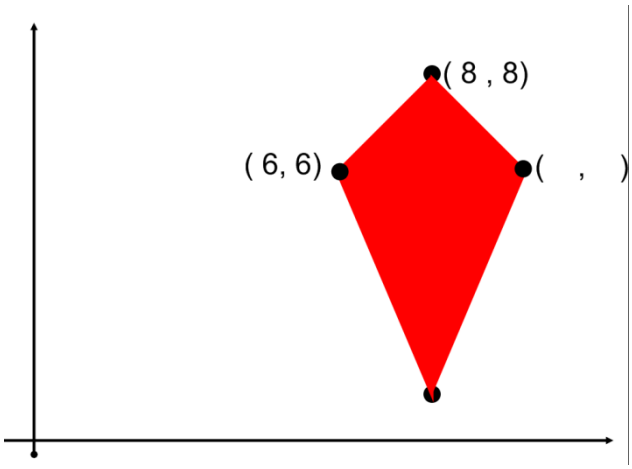
(8 , 8)
(6, 6)
(,)

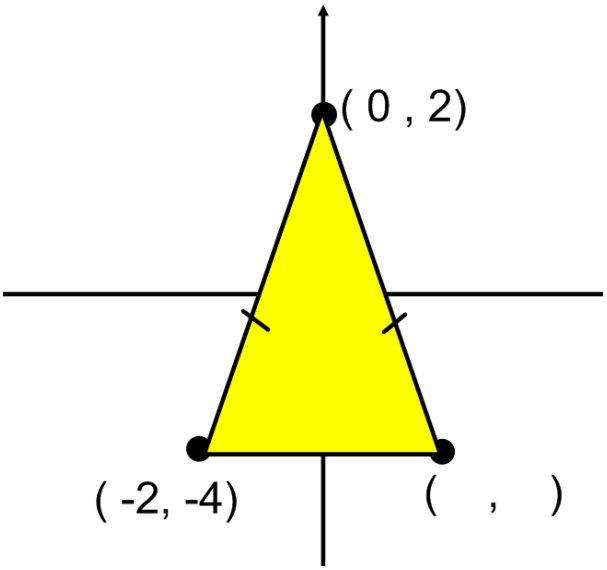
(0 , 2)
(-2, -4)
(,)

The shaded shape is a **square**.

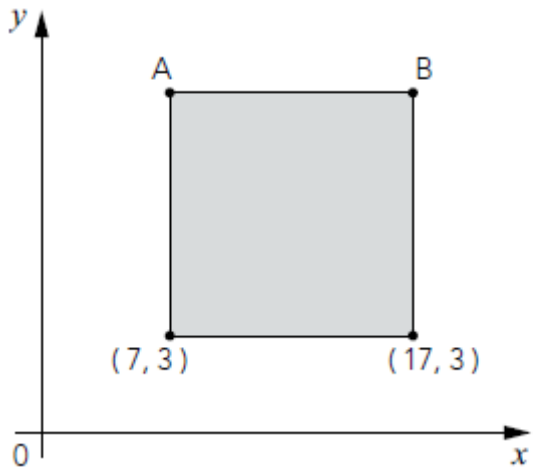

Not drawn accurately

What are the coordinates of A and B?

A (....., ...) B (....., ...)

2 marks

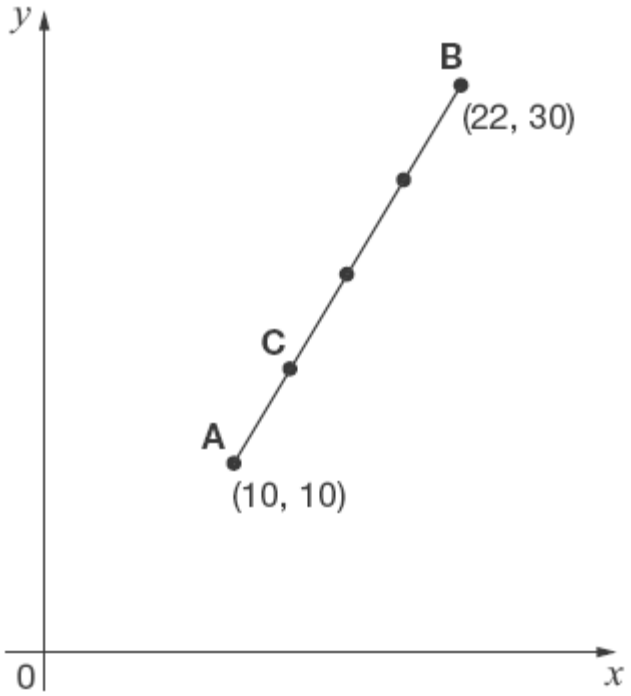

A and **B** are joined by a straight line on coordinate axes.

The dots on the line are equally spaced.